Name_____ **Lesson 20.6**

Camping Trip

You are shopping for a camping trip.
Draw the coins you still need.

Things To Buy	Coins You Have	Coins You Need
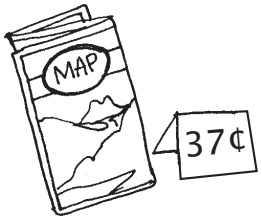	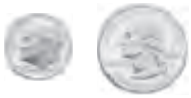	1. 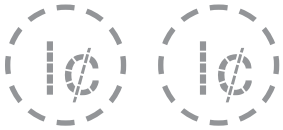
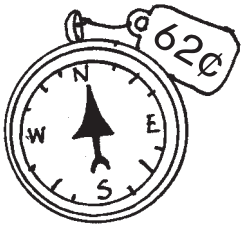	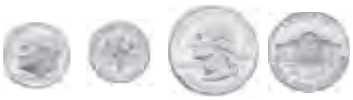	2.
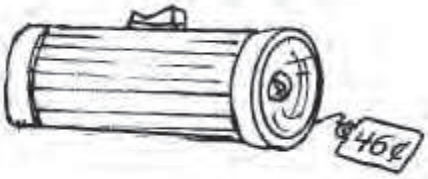	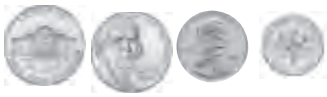	3.
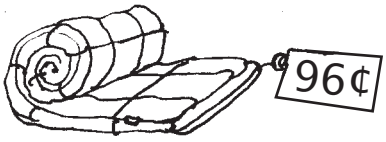	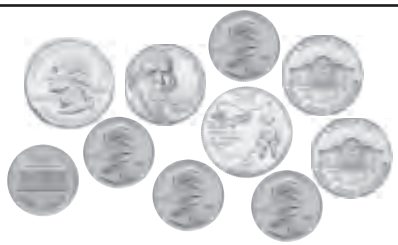	4.

Stretch Your Thinking Ben has 3 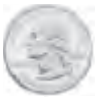 and 1 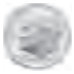 .

Josh has 2 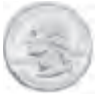 , 2 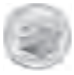 , 2 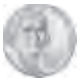 , and 5 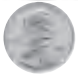 .

Write <, >, or = to compare the amounts. ____ ◯ ____

Enrich
© Harcourt · Grade 1

Please purchase 'docPrint PDF Driver' on http://www.verypdf.com/artprint/index.html to remove this message.